# Counting Practice

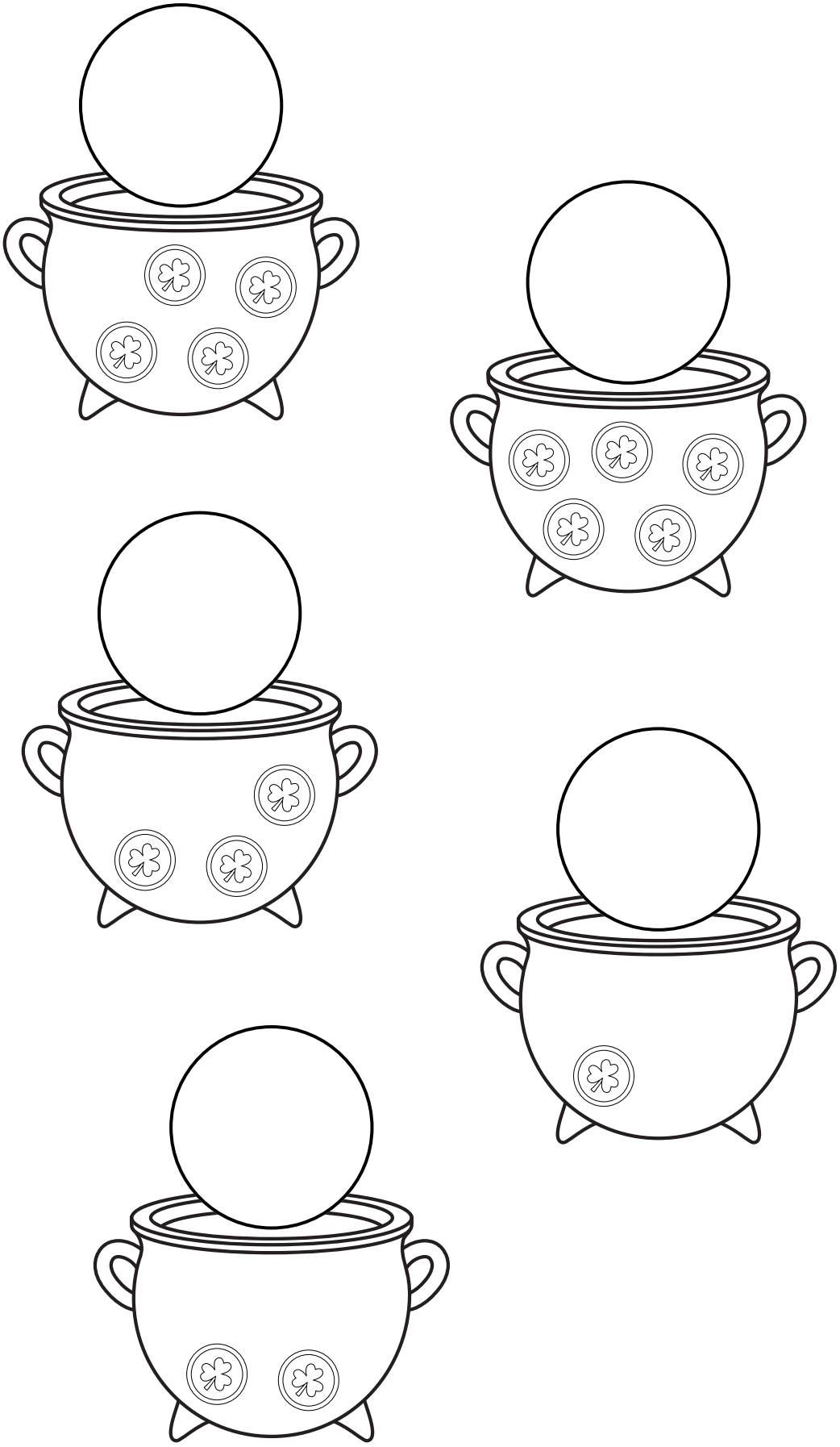

Cut the correct answers from the list and paste them in the right place.

1

2

3

4

5

# Counting Practice

Count the coins and color the correct ones.

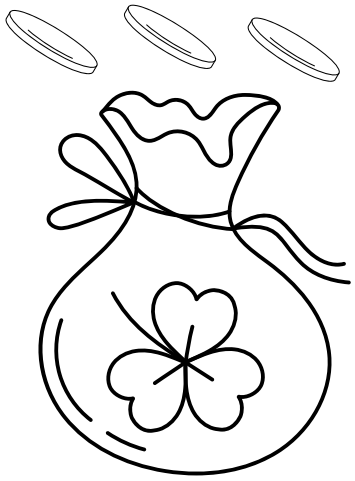

1 4 3

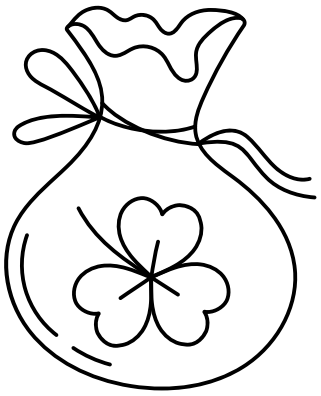

5 0 1

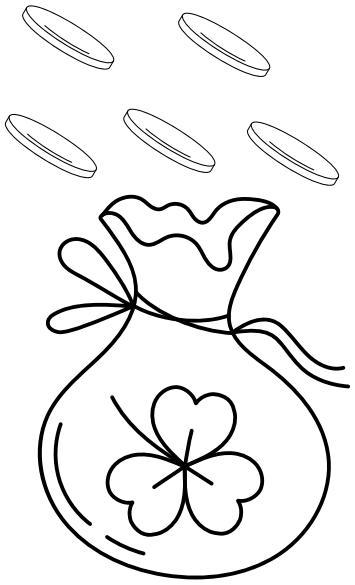

5 6 4

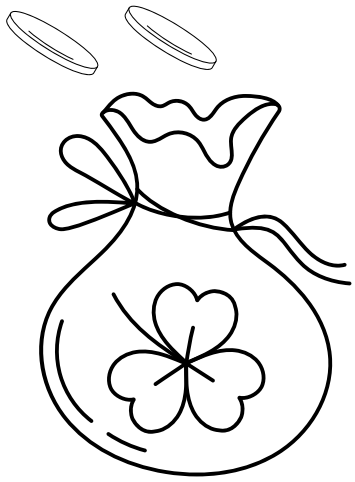

0 2 3

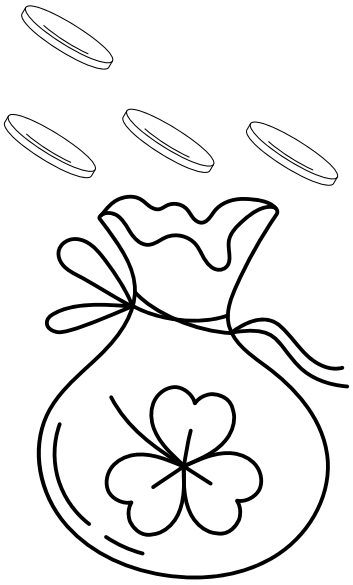

5 3 4

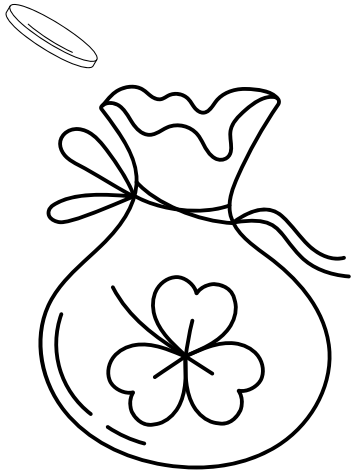

1 3 0

# Counting Practice

How many shamrocks can you count? Write the correct number.

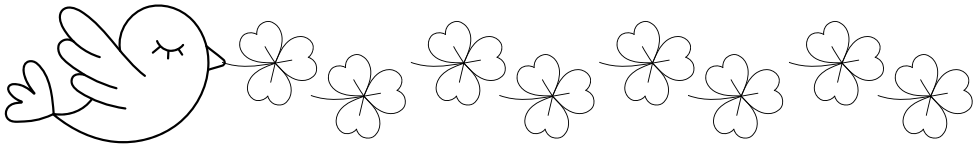

_____

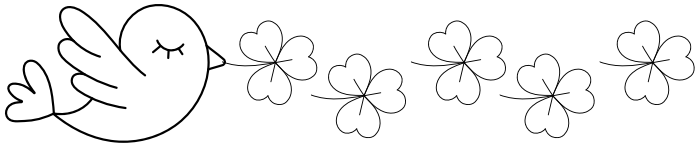

_____

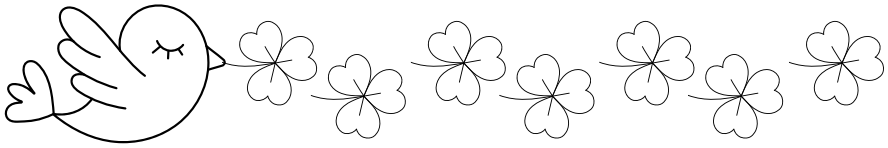

_____

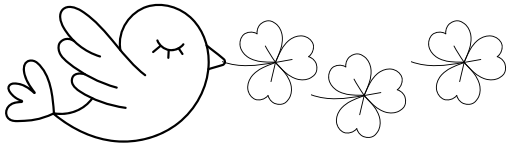

_____

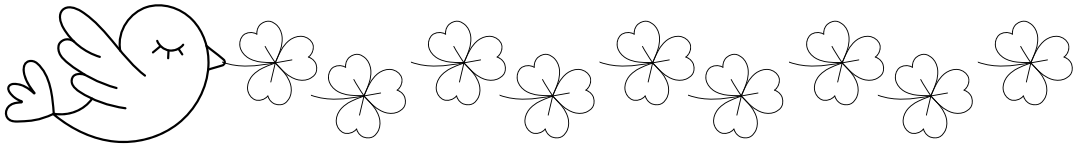

_____

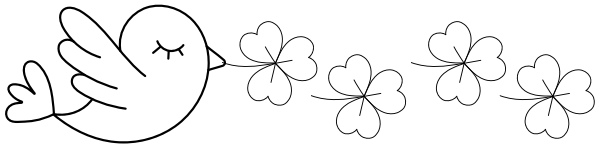

_____

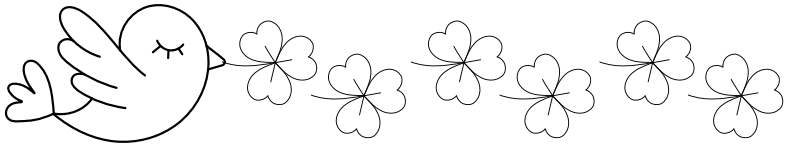

_____

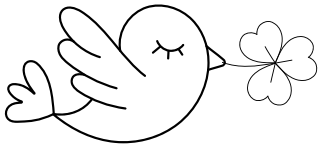

_____

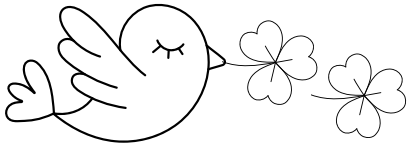

_____

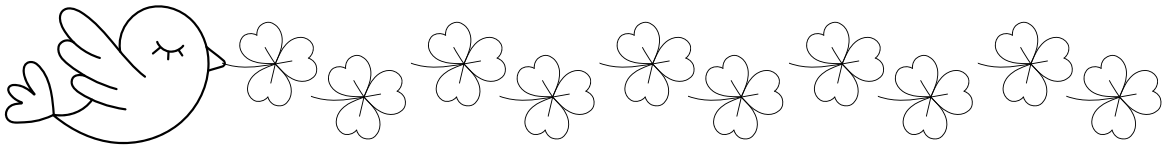

_____